Fesselung ausdenken: A

A1

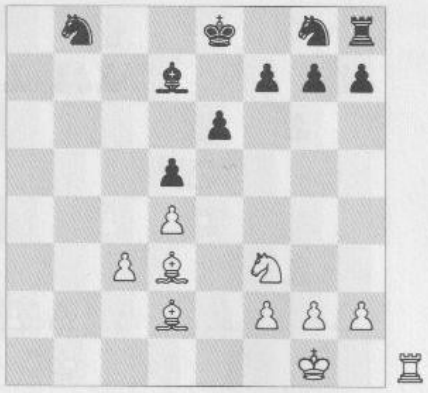

A2

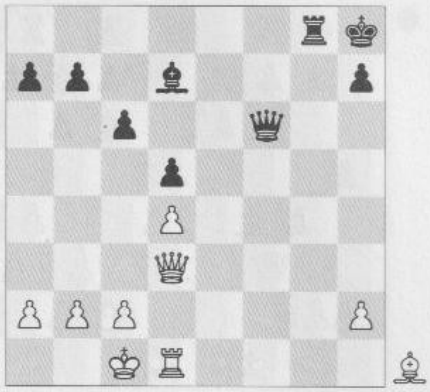

A3

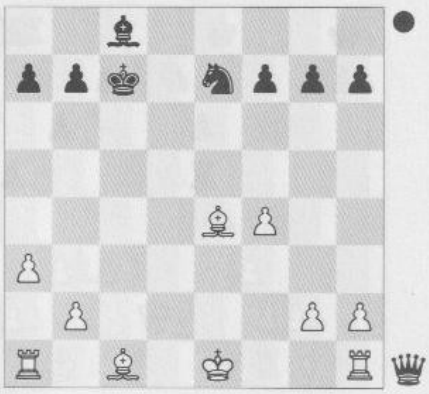

A4

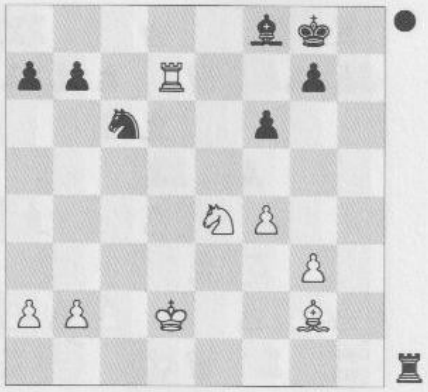

A5

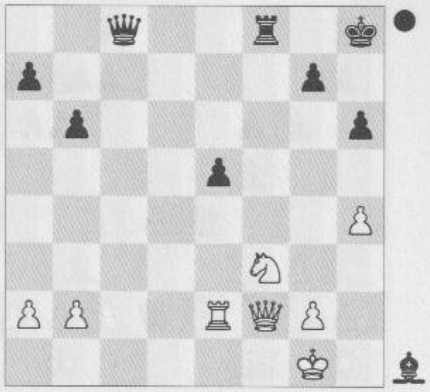

A6

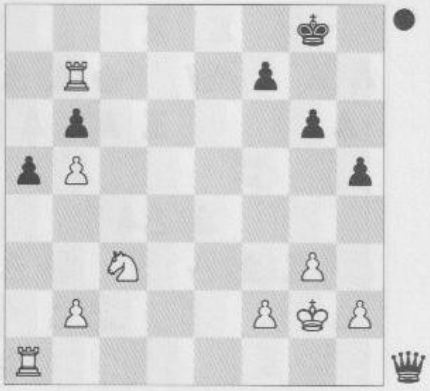

A7

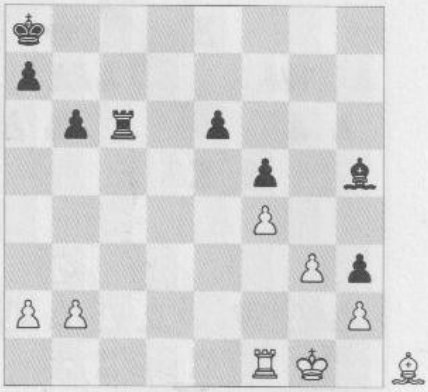

A8

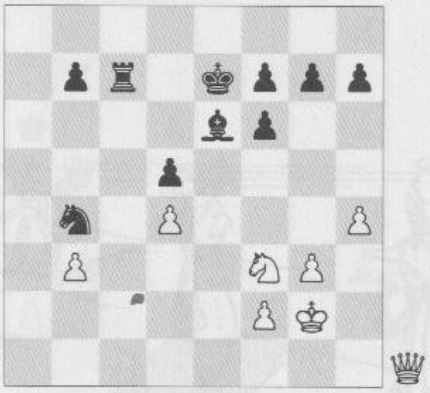

A9

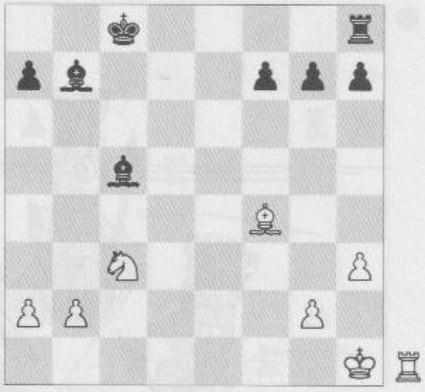

A10

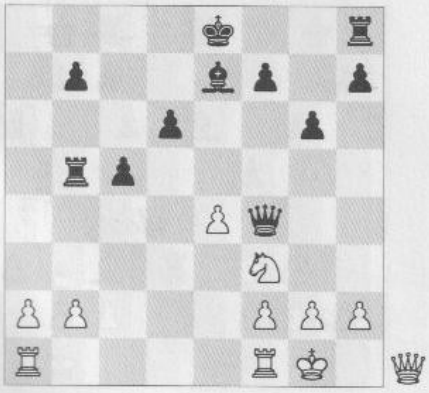

A11

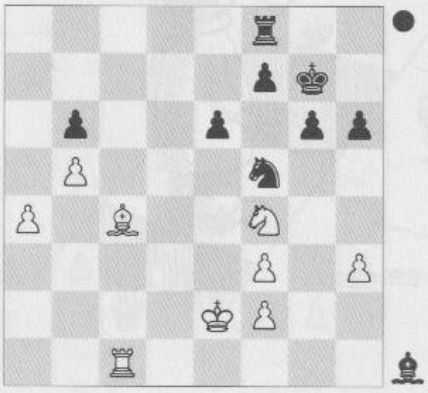

A12

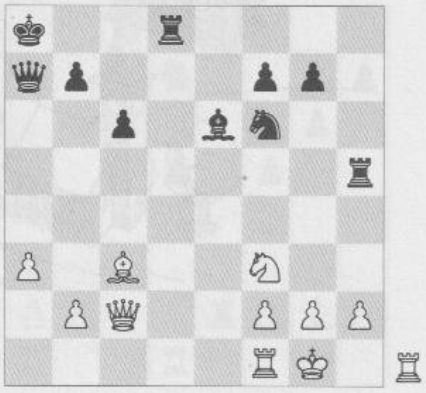

Finde eine Fesselung: B

B1

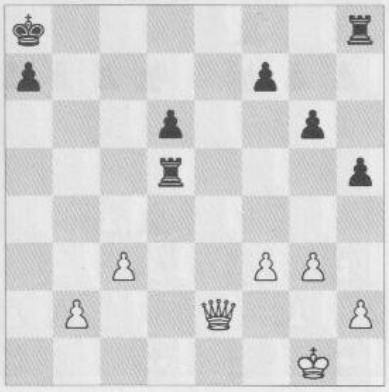

B2

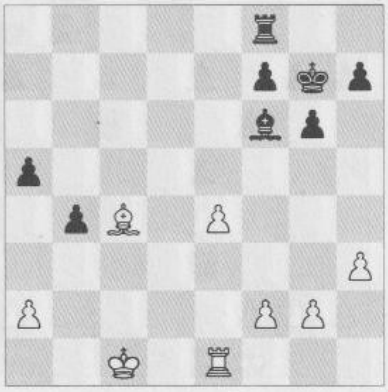

B3

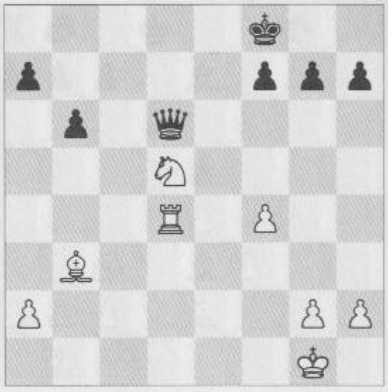

B4

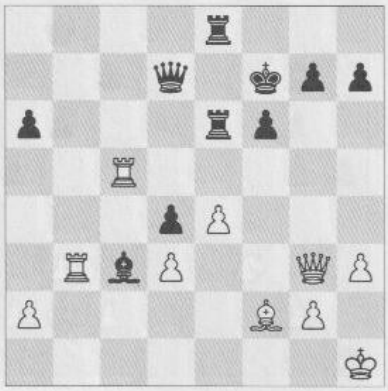

B5

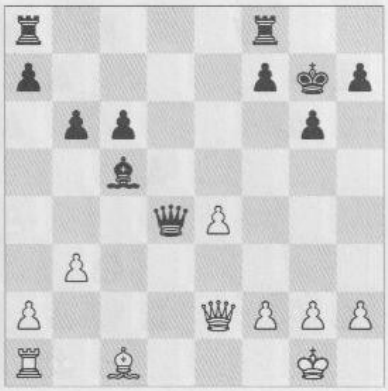

B6

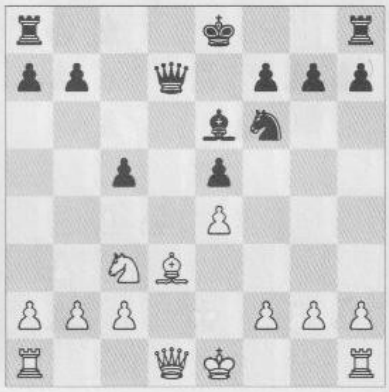

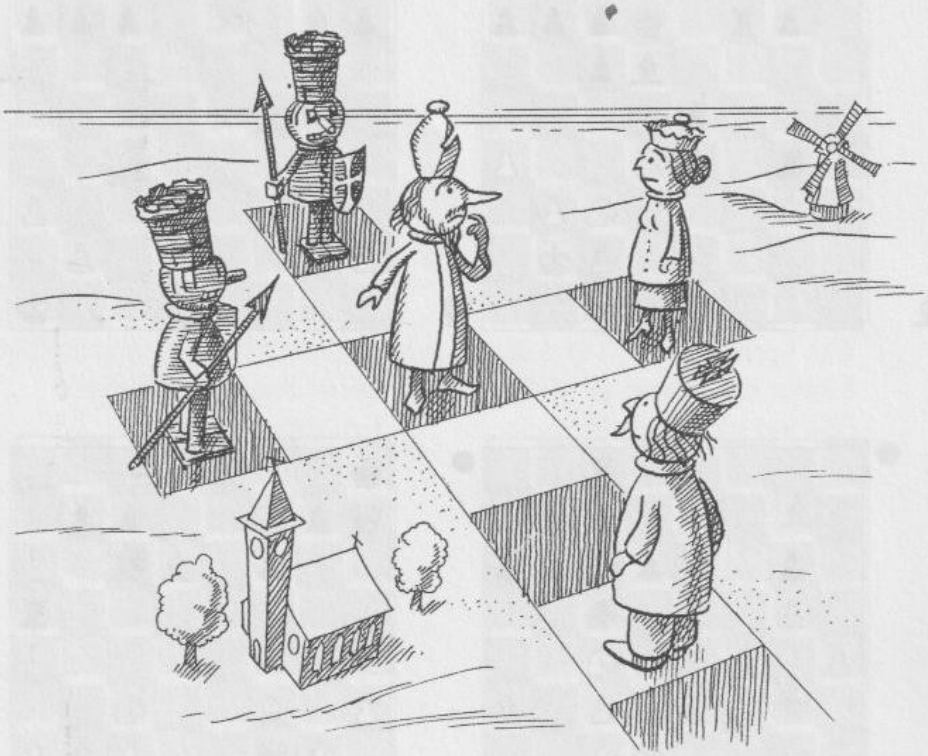

B7

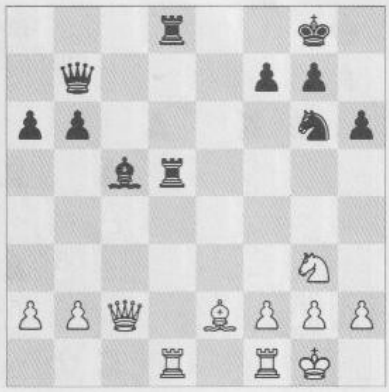

B8

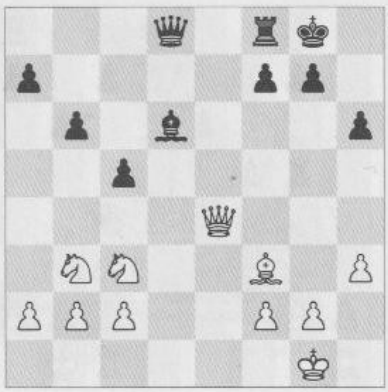

Finde eine Fesselung: C

C1

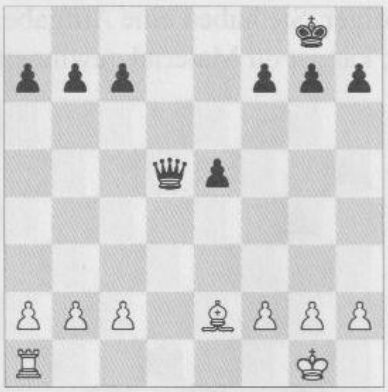

C2

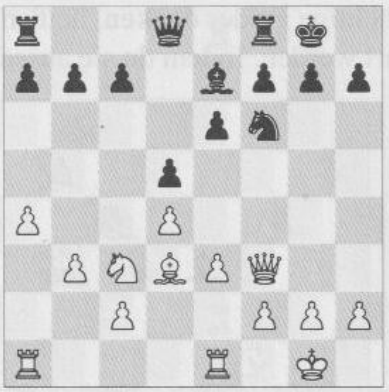

C3

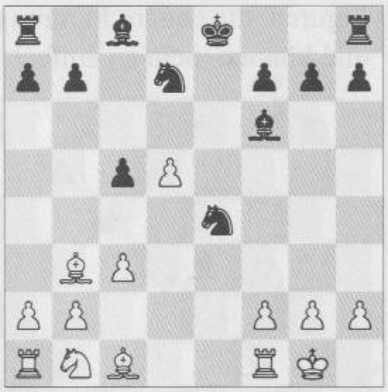

C4

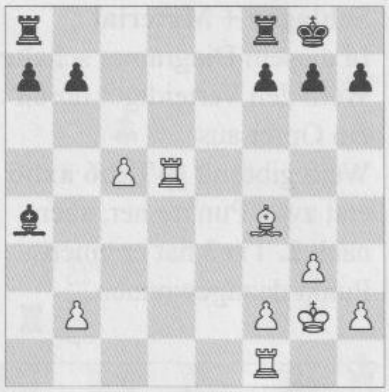

C5

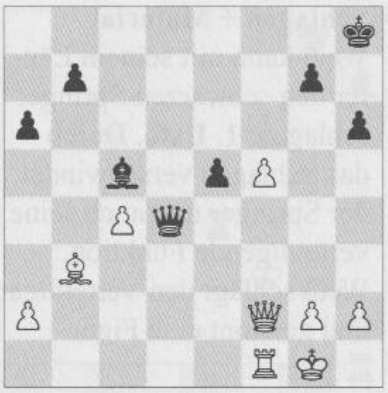

C6

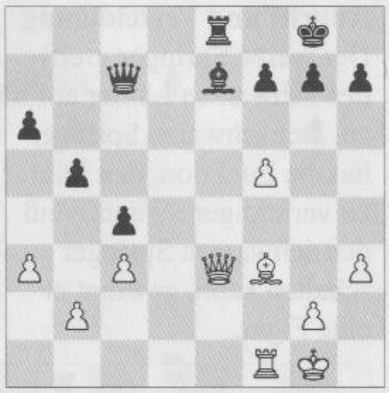

C7

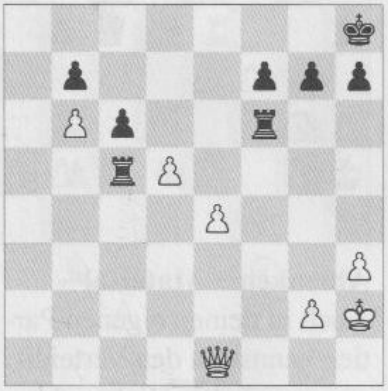

C8

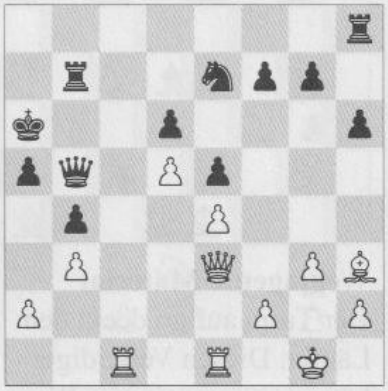

C9

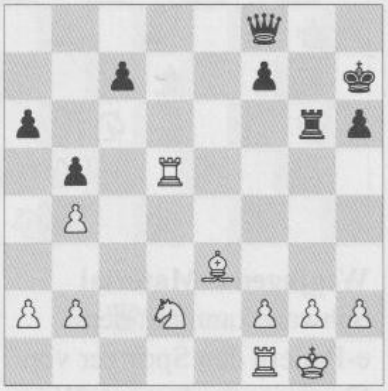

C10

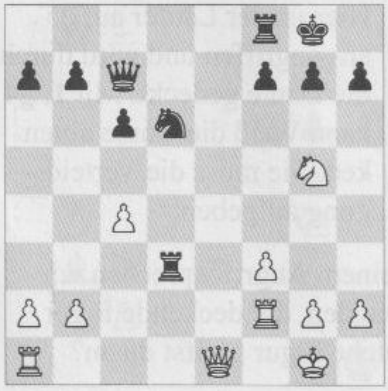

C11

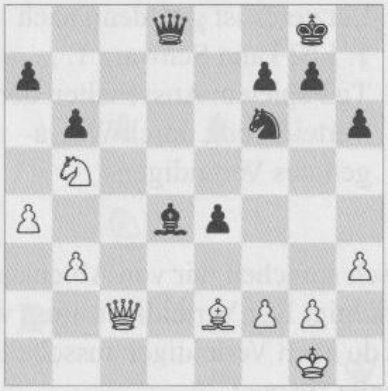

C12

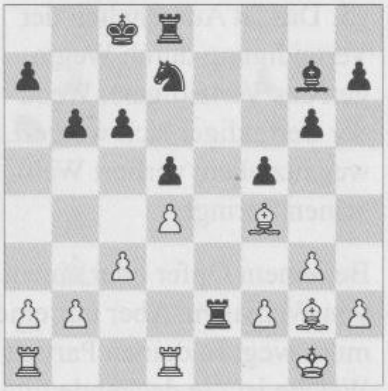